Read, Write and Compare the Time: Tell the Time to the Minute

I can convert between units of time (ACMMG085).

I can use 'a.m.' and 'p.m.' notation to solve simple time problems. (ACMMG086)

Write in digital format. Include 'am' or 'pm' next to your answer.

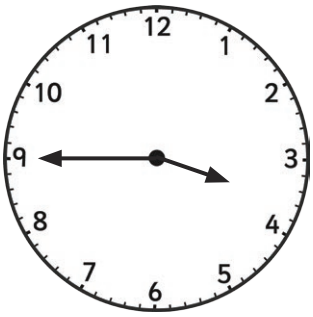

In the morning

_____

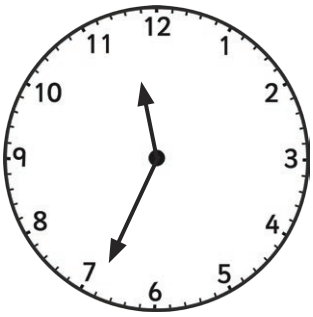

In the evening

_____

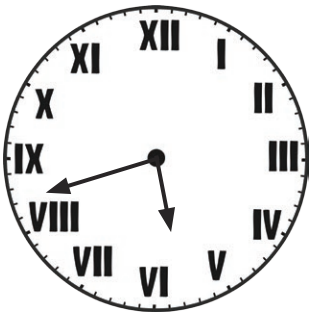

In the afternoon

_____

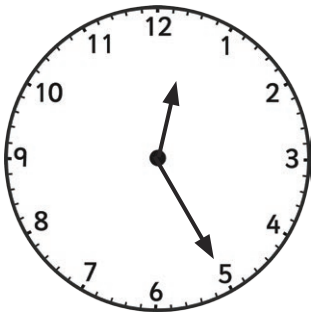

In the early morning

_____

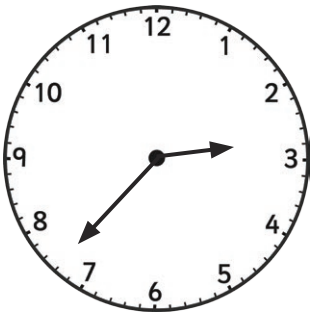

In the afternoon

_____

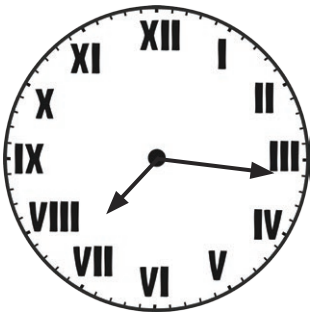

In the morning

_____

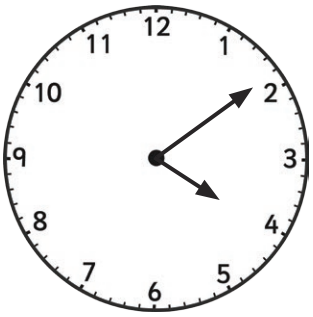

In the morning

_____

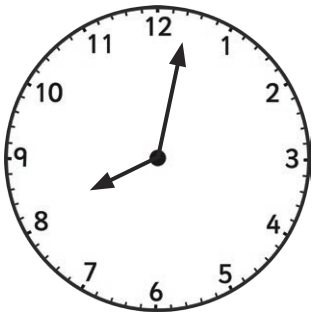

In the evening

_____

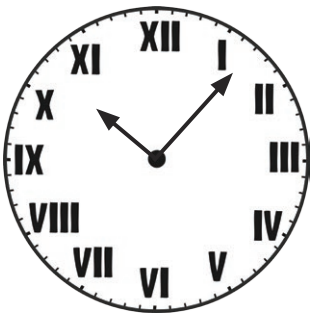

In the morning

_____

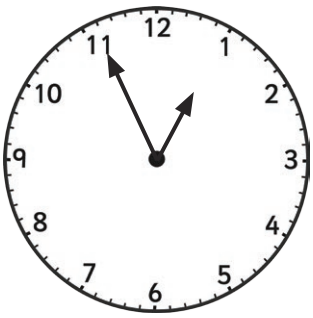

In the afternoon

_____

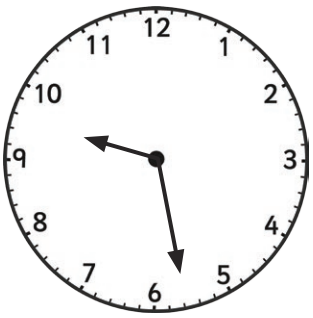

In the evening

_____

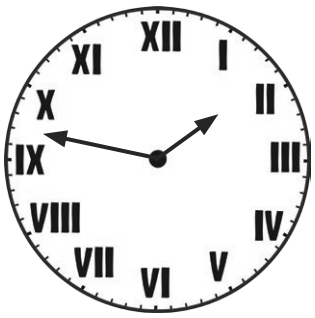

In the afternoon

_____

visit twinkl.com

Read, Write and Compare the Time: Match Analogue to Digital

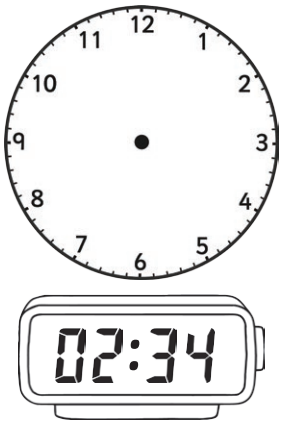

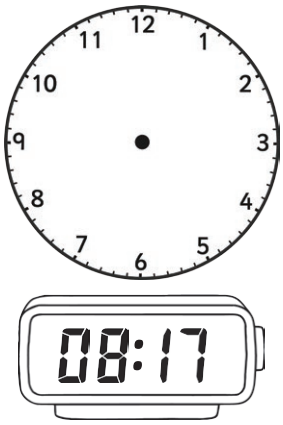

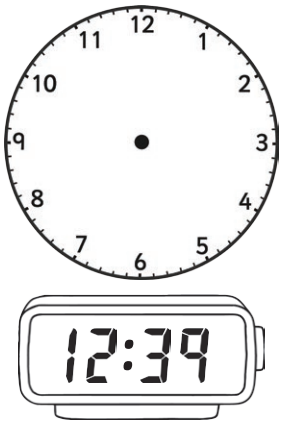

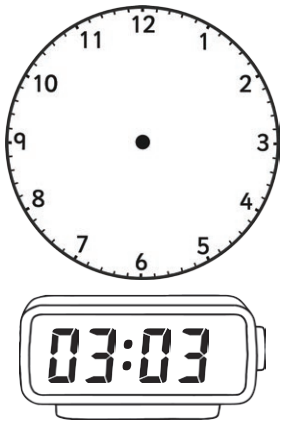

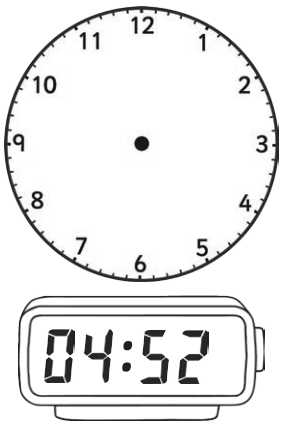

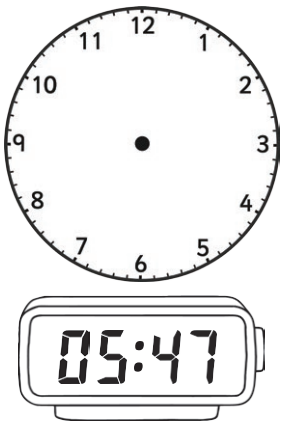

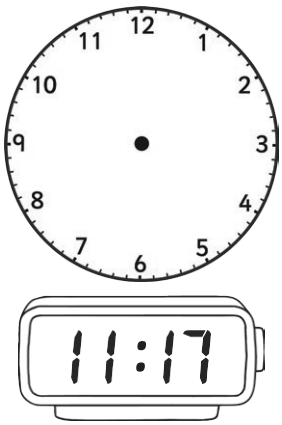

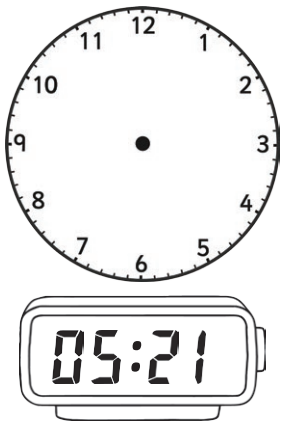

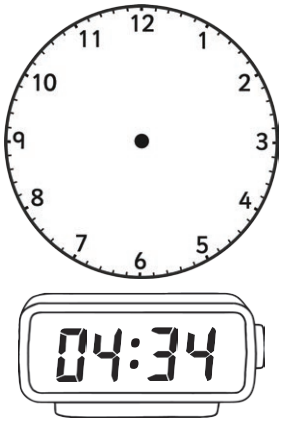

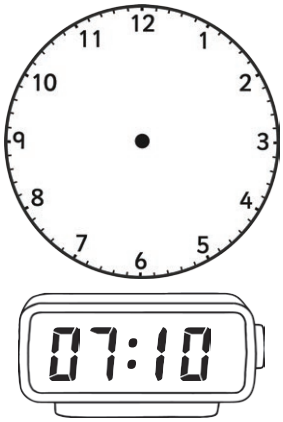

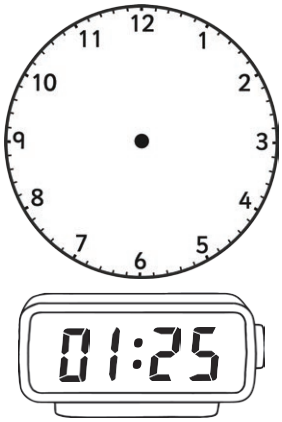

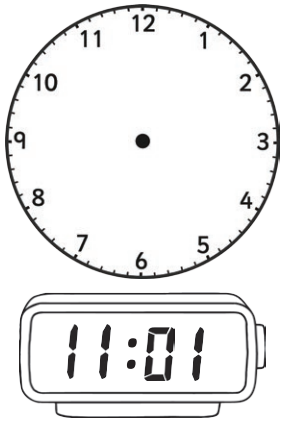

Follow the instructions and draw the time on the analogue clock.

visit twinkl.com

Read, Write and Compare the Time: 12-Hour and 24-Hour Answers

Write in digital format. Include 'am' or 'pm' next to your answer.

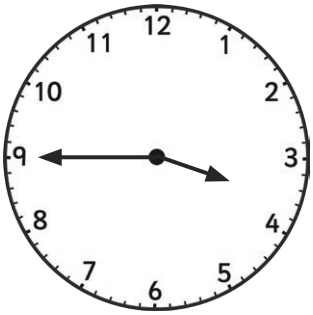

In the morning
3:45 a.m.

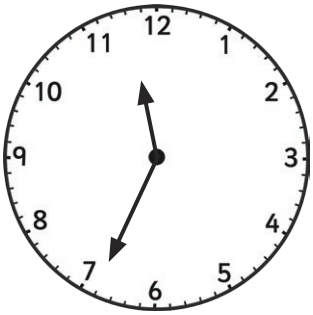

In the evening
11:34 p.m.

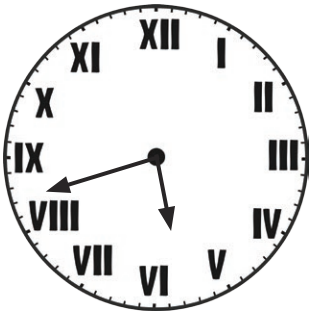

In the afternoon
5:42 p.m.

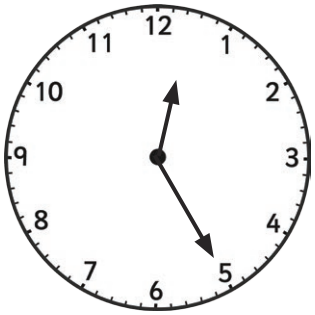

In the early morning
12:25 a.m.

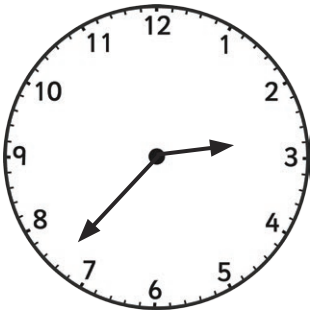

In the afternoon
2:37 p.m.

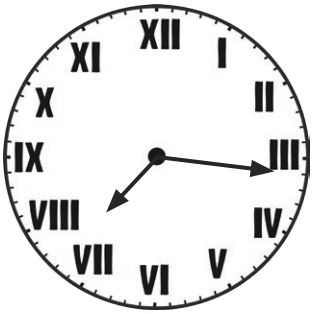

In the morning
7:16 a.m.

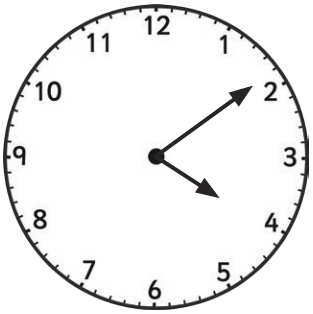

In the morning
4:09 a.m.

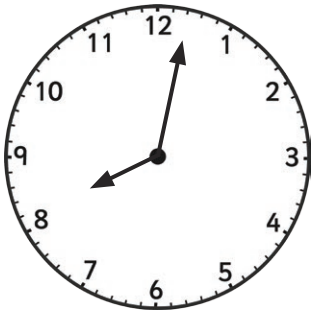

In the evening
8:02 p.m.

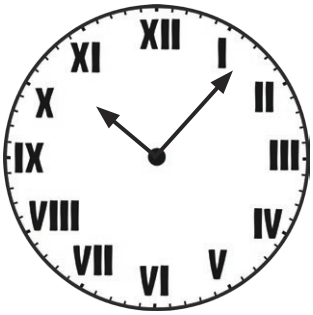

In the morning
10:07 a.m.

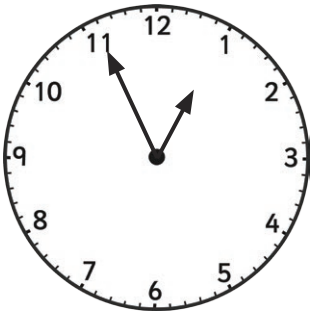

In the afternoon
12:56 p.m.

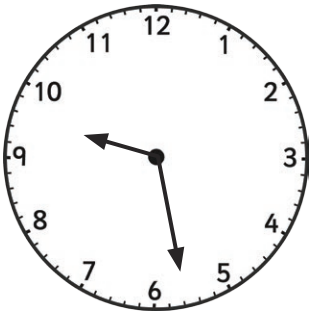

In the evening
9:28 p.m.

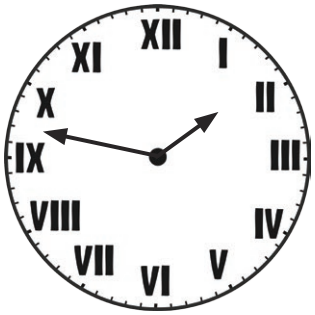

In the afternoon
1:47 p.m.

Read, Write and Compare the Time: Match Analogue to Digital Answers

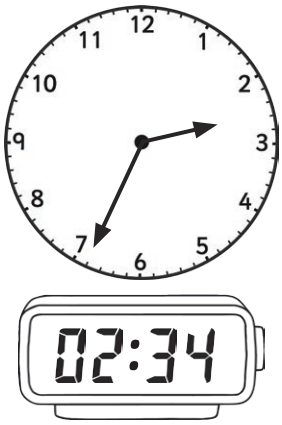

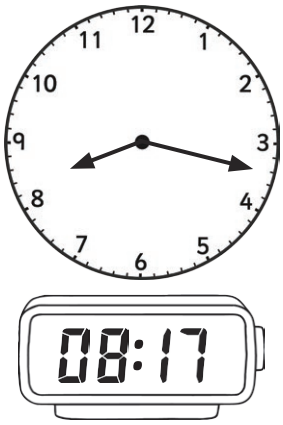

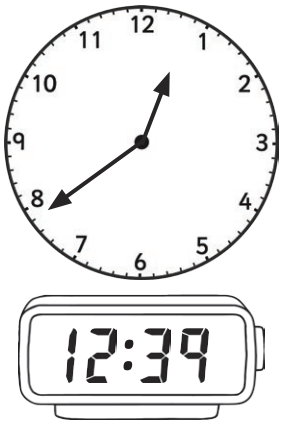

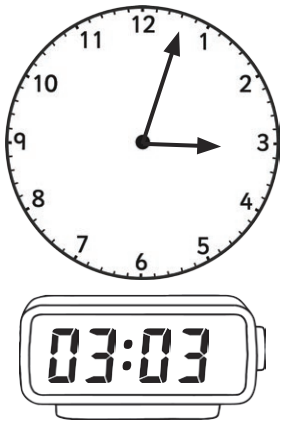

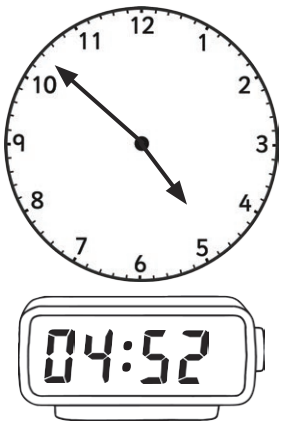

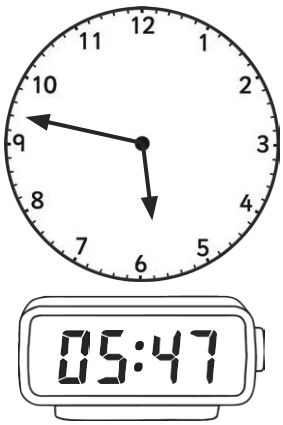

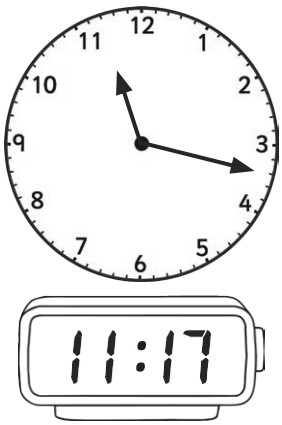

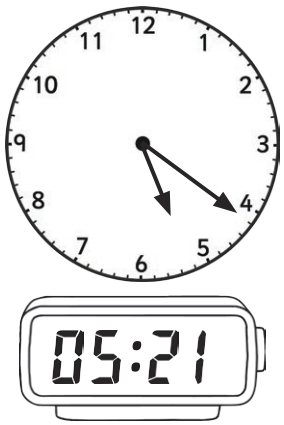

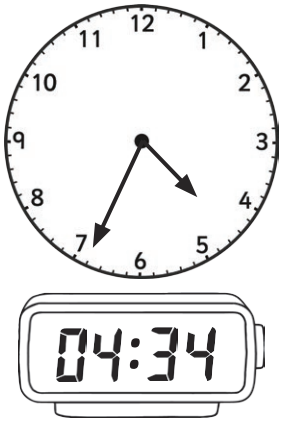

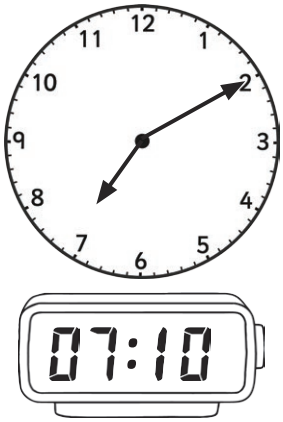

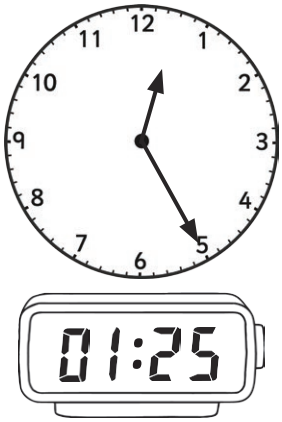

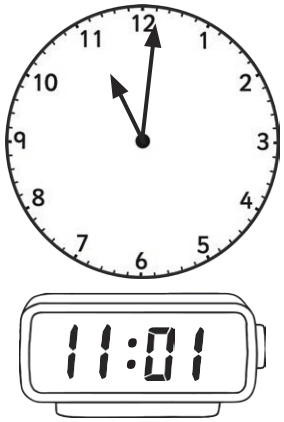

Follow the instructions and draw the time on the analogue clock.